






Number workout

Animal Matching - Numbers to 10

How many animals in each group?

Count them, and then write the number in the circle.



Now write each number on the number line.

0		2		4			7			
---	--	---	--	---	--	--	---	--	--	--

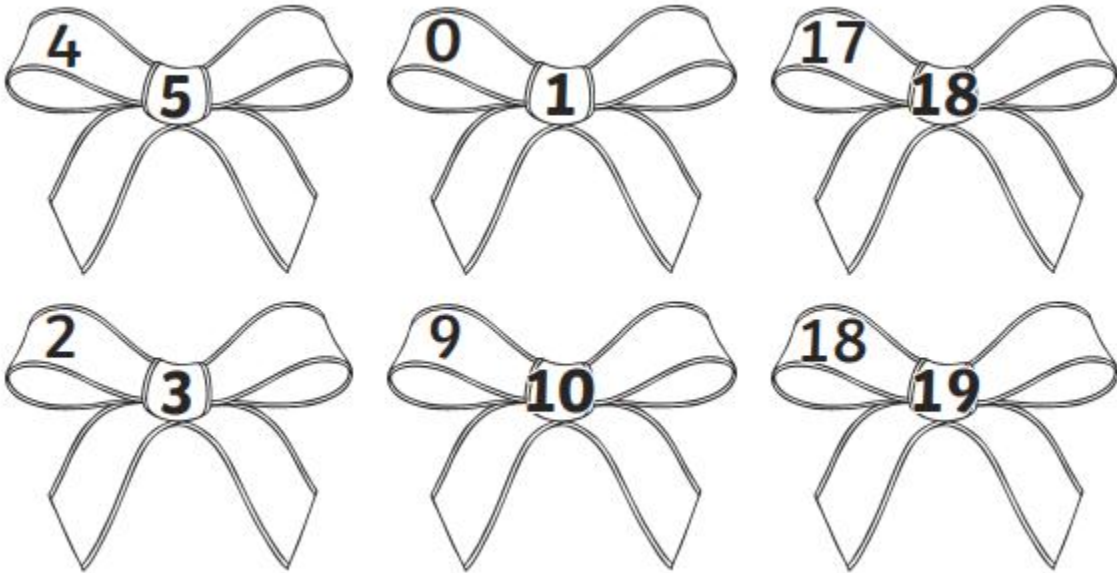
Place Value (Part 2)

One more and One less

Write the missing numbers on the bow.


Activity 1

Write one more.



Activity 2

Write one less.



Activity 3

Write one more and one less.

