Number workout
Match the number 11-20

Match each number to its word by drawing a line.

15	sixteen
11	twenty
18	thirteen
20	seventeen
13	fifteen
14	nineteen
16	eleven
17	eighteen
12	fourteen
19	twelve

Position and Direction
Turns

If you are struggling with any of the activities, there are shapes on the next page which you can cut out to help you decide how they have turned.

These shapes are turning in a clockwise direction.

Activity 1

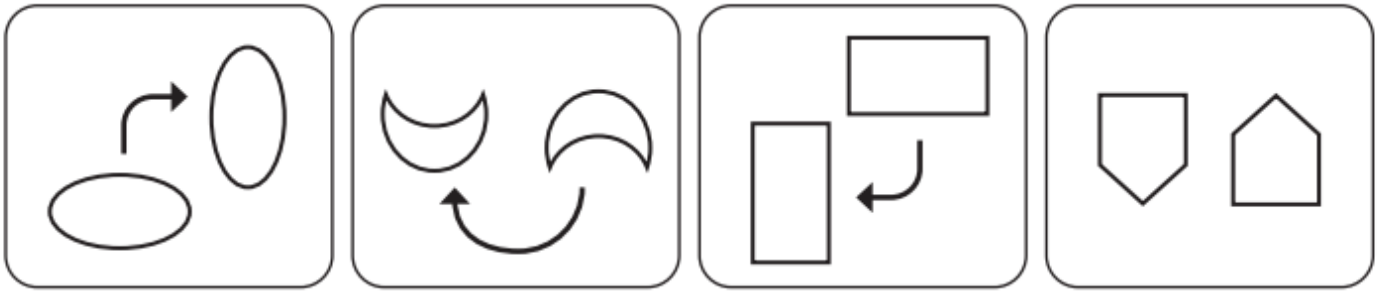

Describe the turns that these shapes have made. quarter half

_____ turn _____ turn _____ turn _____ turn

Activity 2

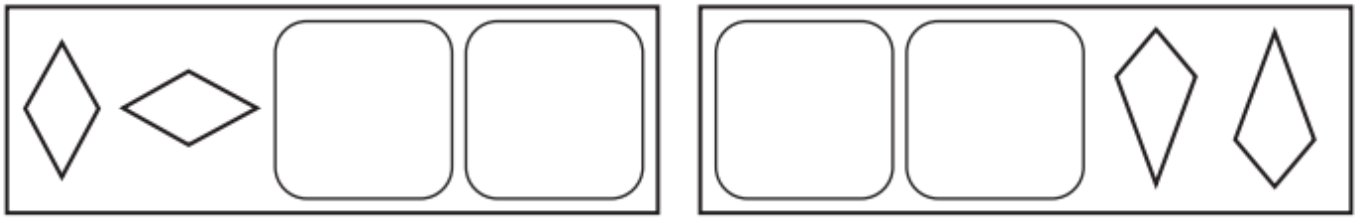

Turn the shapes to finish the patterns.

Which word describes the turns? quarter half

The rhombus made _____ turns. The kite made _____ turns.

Activity 3

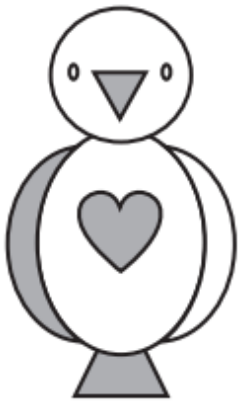

Turn the shapes to finish the picture.

quarter

half

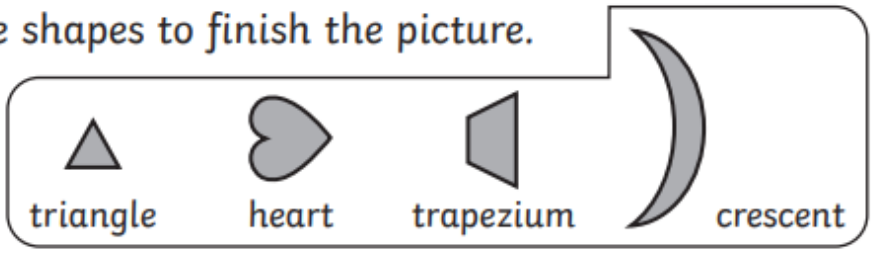

The triangle makes a _____ turn.

The heart makes a _____ turn.

The trapezium makes a _____ turn.

The crescent makes a _____ turn.

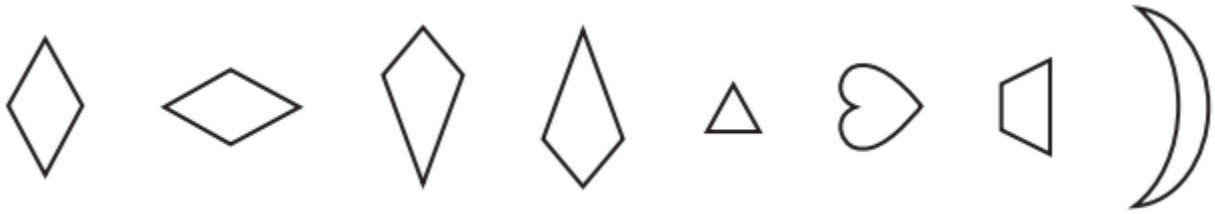

If you need to, cut these shapes out to help you work out the answers to the questions above.