Place Value (Part 2)

Finding ten more or less than a given number

Activity 1 - Look at the amounts these children have saved. How much would they have if they spent £10 or if they saved £10 more?

1.

- £10	£37	+ £10

2.

	£13	

3.

	£48	

4.

	£93	

5.

	£109	

6.

	£131	

7.

	£10	

8.

	£198	

Finding 100 more or less than a given number

Activity 2 - Can you find 100 more than and 100 less than the number in the robot's tummy?

E.g.

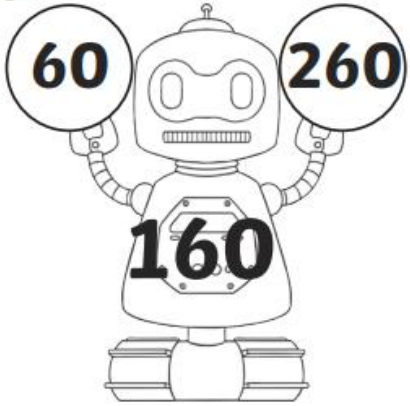

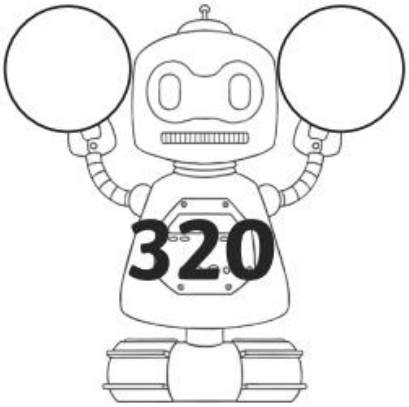

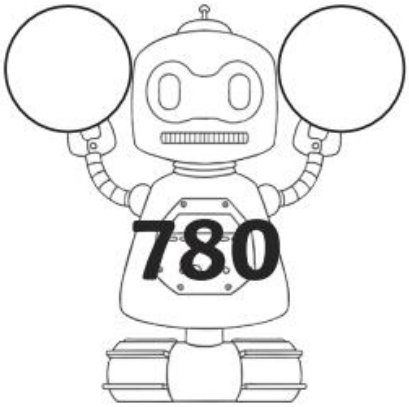

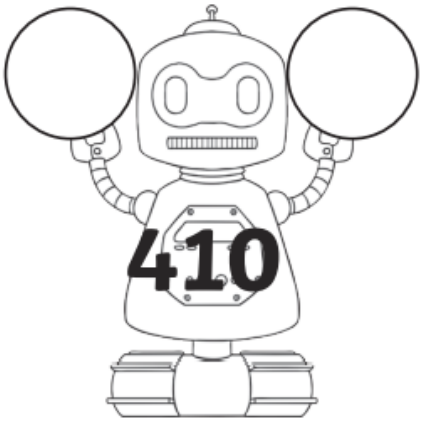
410

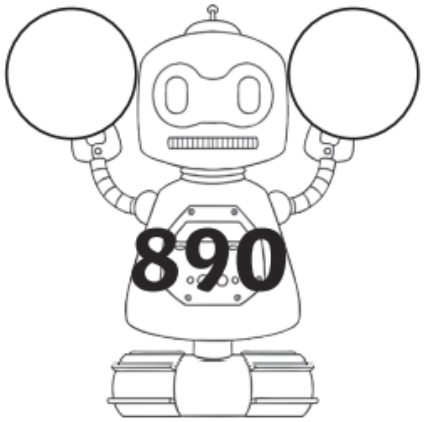
890

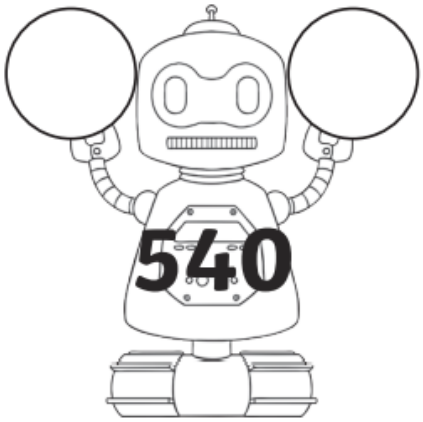
540

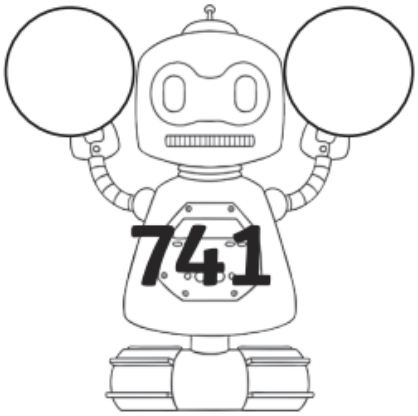
741

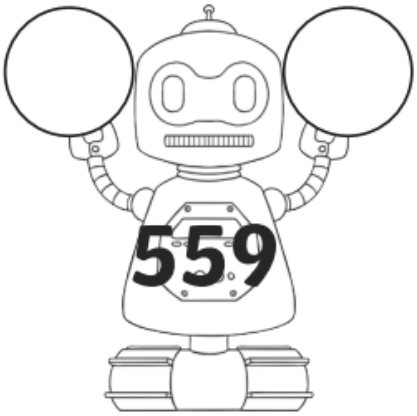
559

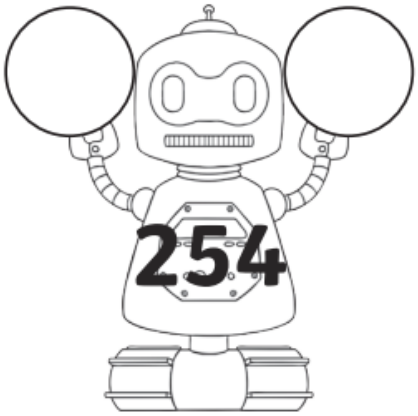
254

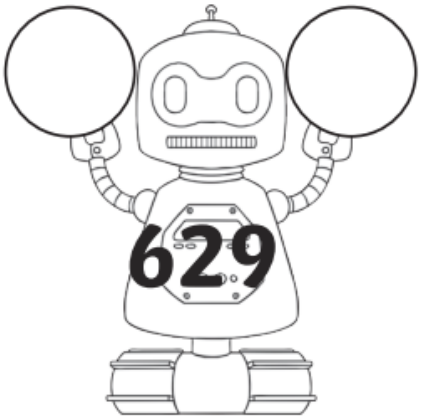
629

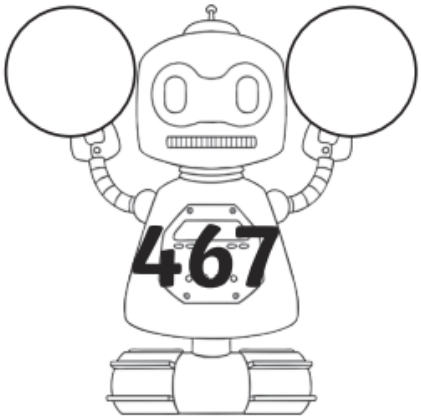
467

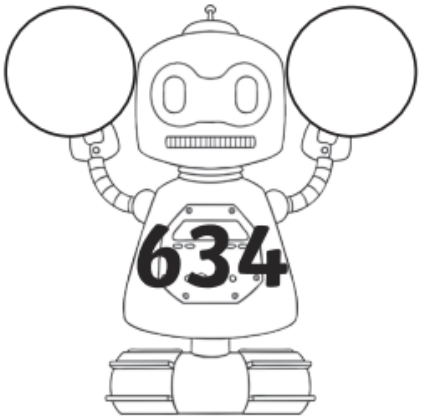
634

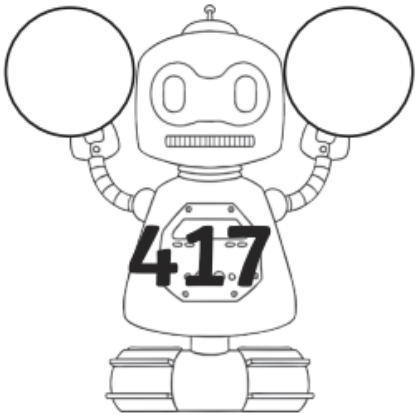
417

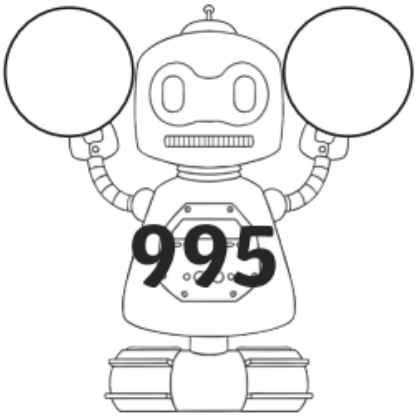
995

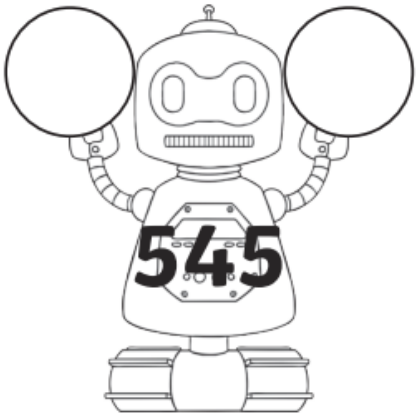
545

Ordering numbers

Activity 3

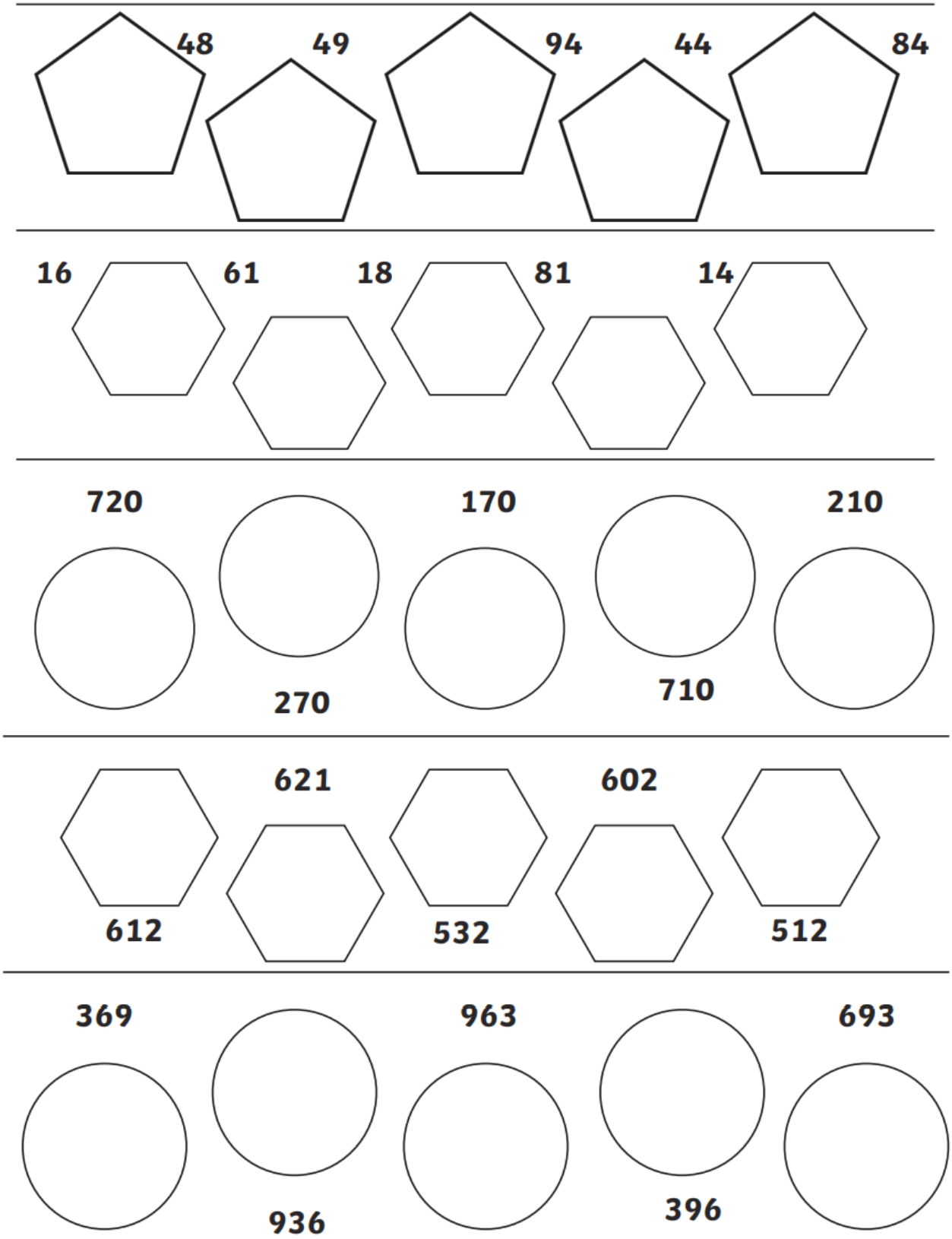

– Fill in the spaces below with the numbers in order from smallest to largest.