Angles

Right angles as degrees of turn

Activity 1

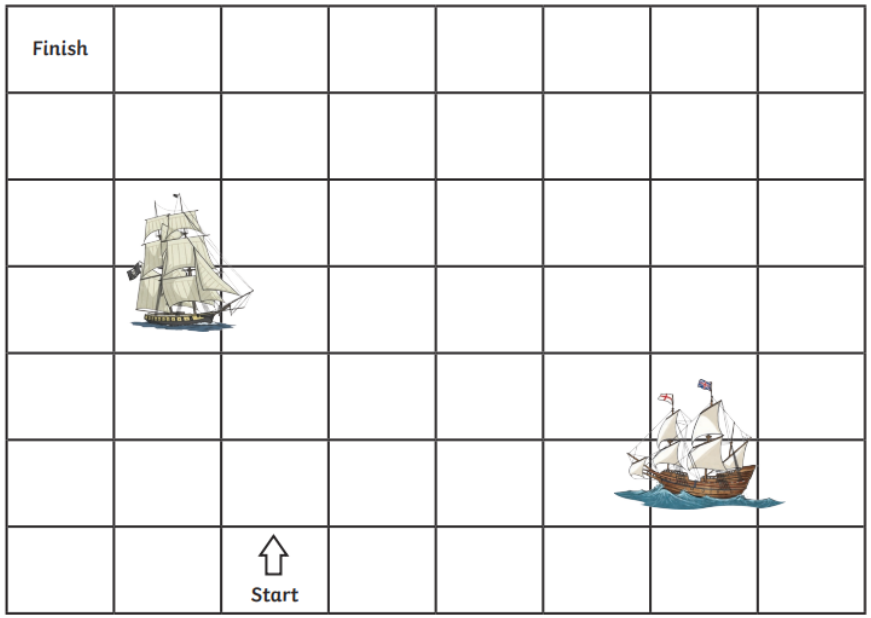

– Follow the directions to sail safely across the ocean.

1. Forward 2 squares
2. Right angle turn clockwise
3. Forward 2 squares
4. Right angle turn anticlockwise
5. Forward 2 squares
6. Three quarter turn anticlockwise
7. Forward 3 squares
8. Right angle turn anticlockwise
9. Forward 2 squares
10. Three quarter turn clockwise
11. Forward 7 squares

Activity 2

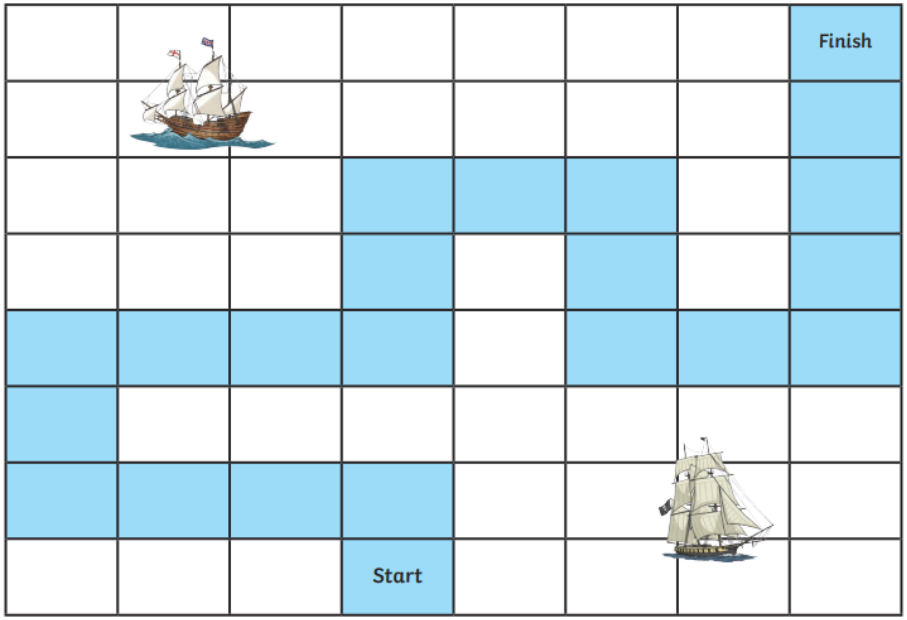

– Can you write the directions which will allow safe passage across this dangerous sea?

1.
2.
3.
4.
5.
6.
7.
8.
9.
10.
11.
12.
13.
14.
15.
16.
17.

Greater than or less than a right angle

Activity 3 – Insert one of the symbols below into each box and decide whether each angle is acute, obtuse or a right angle. The first one has been done for you.

<	>	=

e.g.	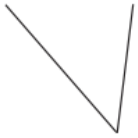		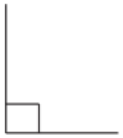
	Acute	<	Right angle
1.	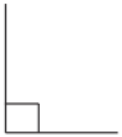		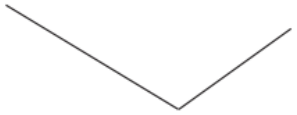
2.	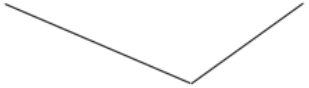		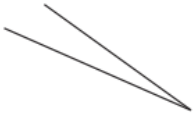
3.	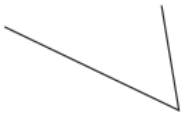		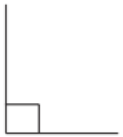

4.	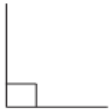		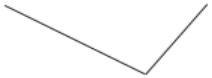
5.	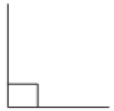		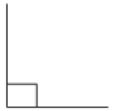
6.	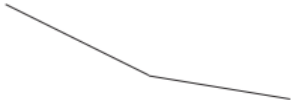		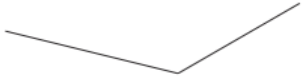
7.	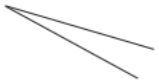		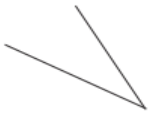
8.	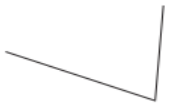		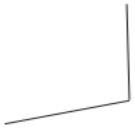